Maths Période 5
Partages

1

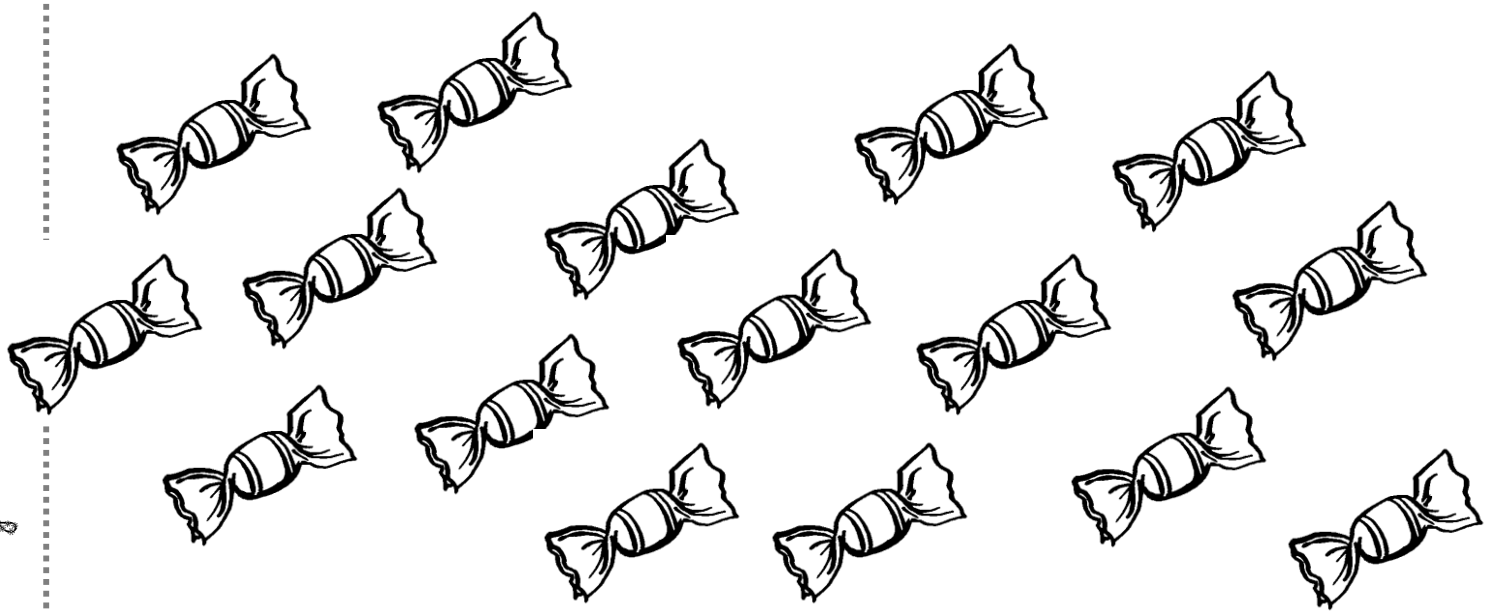

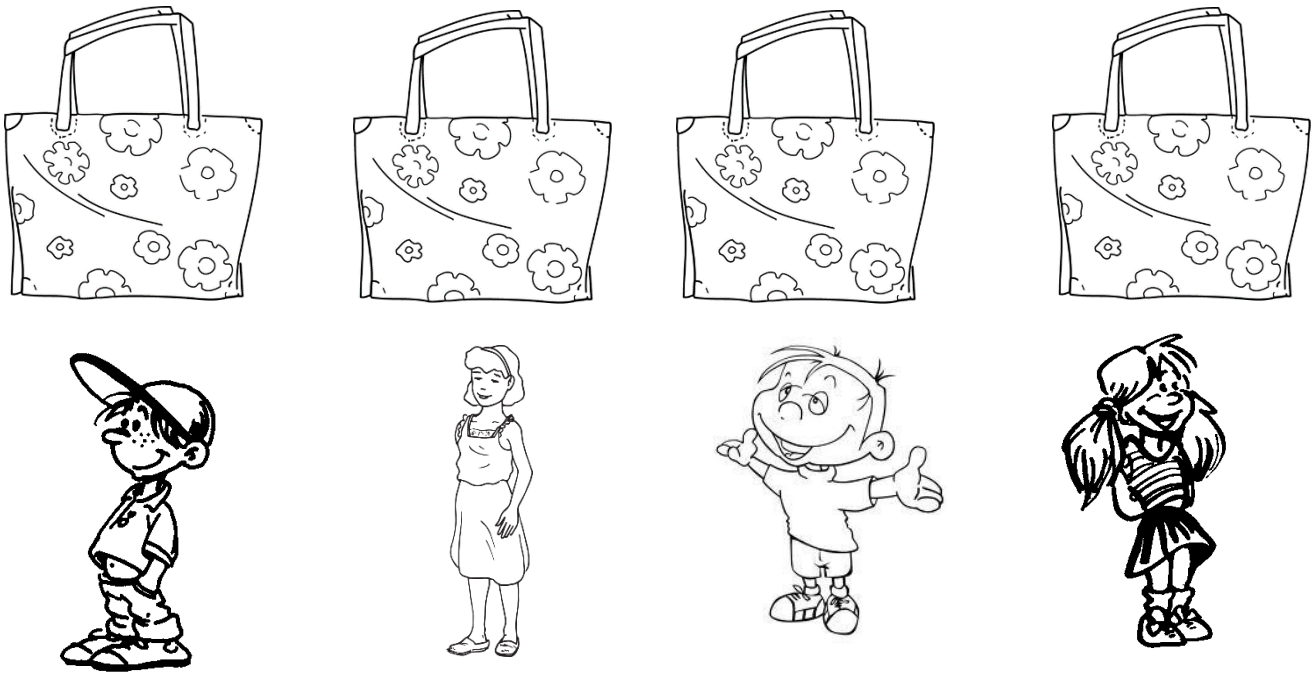

Trace des traits pour partager les bonbons entre les enfants.

2

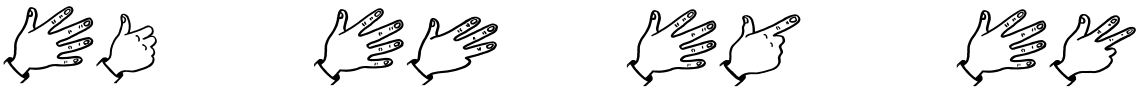

Ecris le nombre de doigts.

www.maitresseautableau.eklablog.com

Maths Période 5
Partages

1

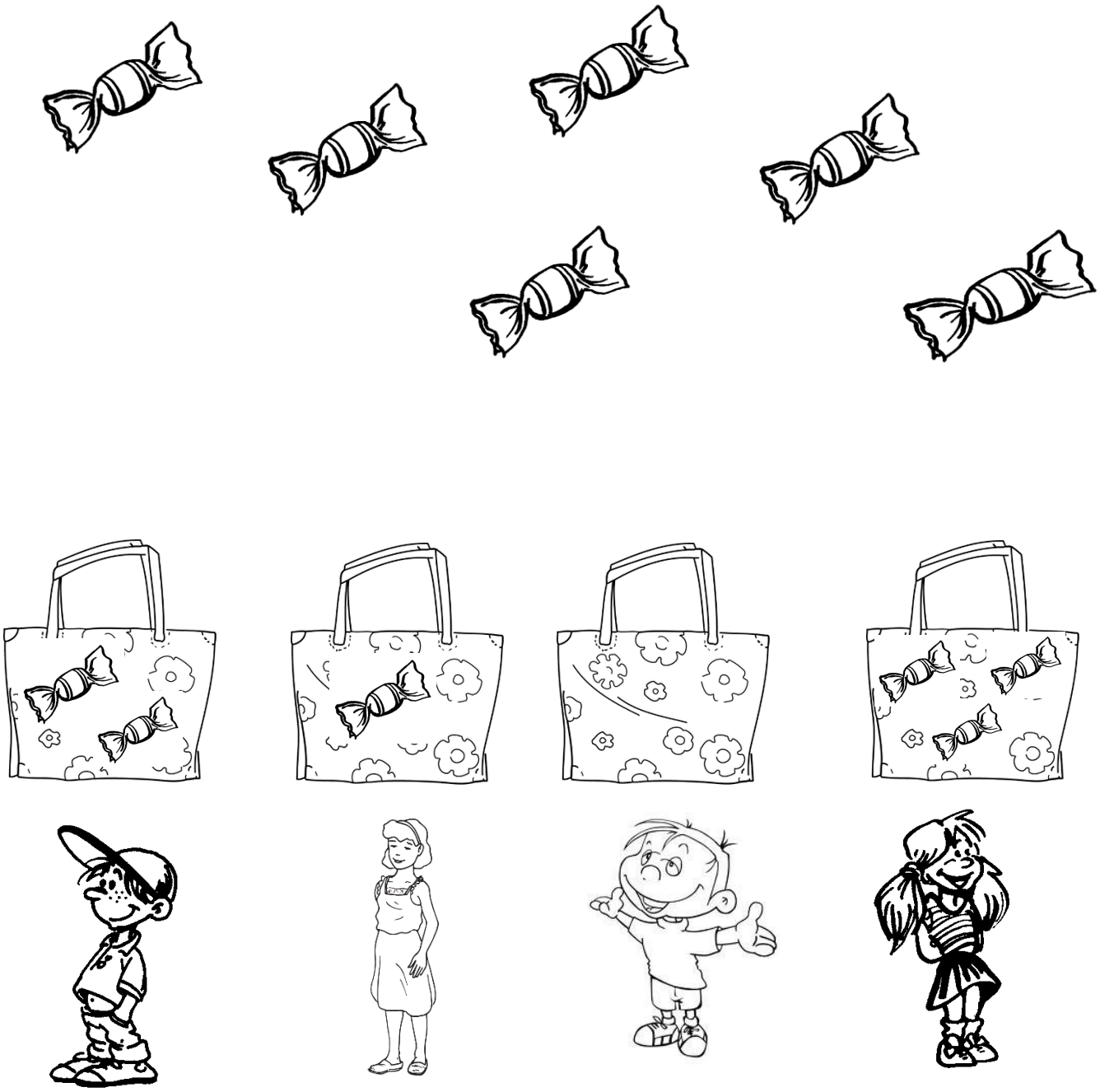

Termine le partage des bonbons.

www.maitresseautableau.eklablog.com

2

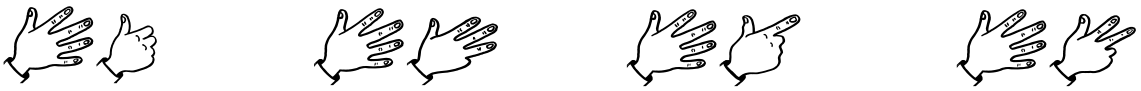

Ecris le nombre de doigts.
